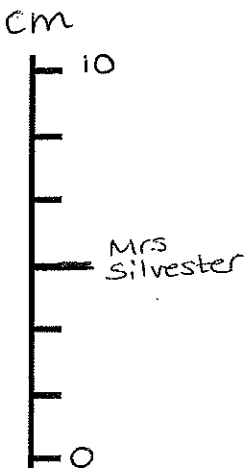

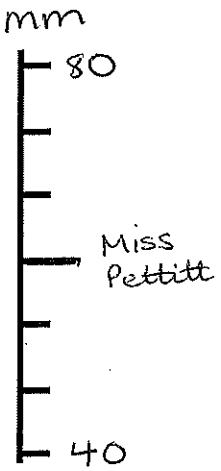

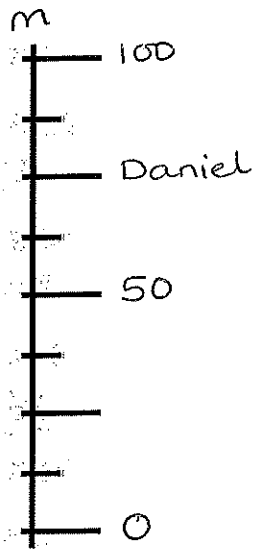

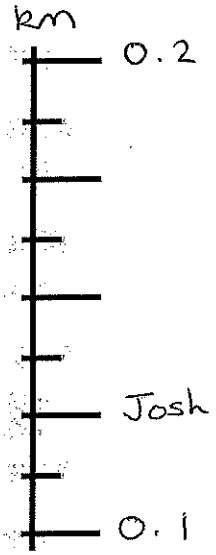

Mrs Silvester and Miss Pettitt measure their pencils. What is the difference in length?

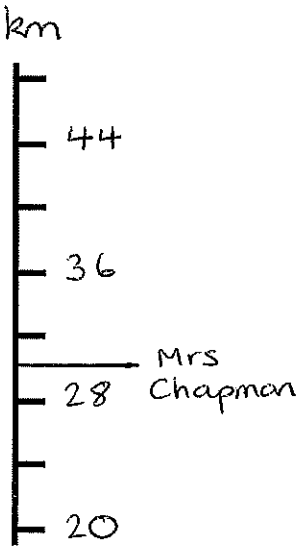

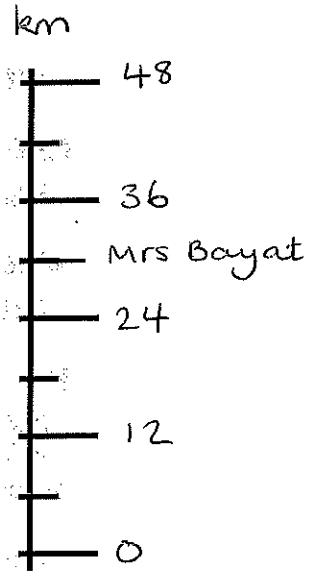

Daniel and Josh see how far they can run in 20 seconds. What is the difference between how far they've run?

Mrs Chapman and Mrs Bayat drive to London using a different route. How far have they travelled **in total** after one hour?