I Spy and Count to 20

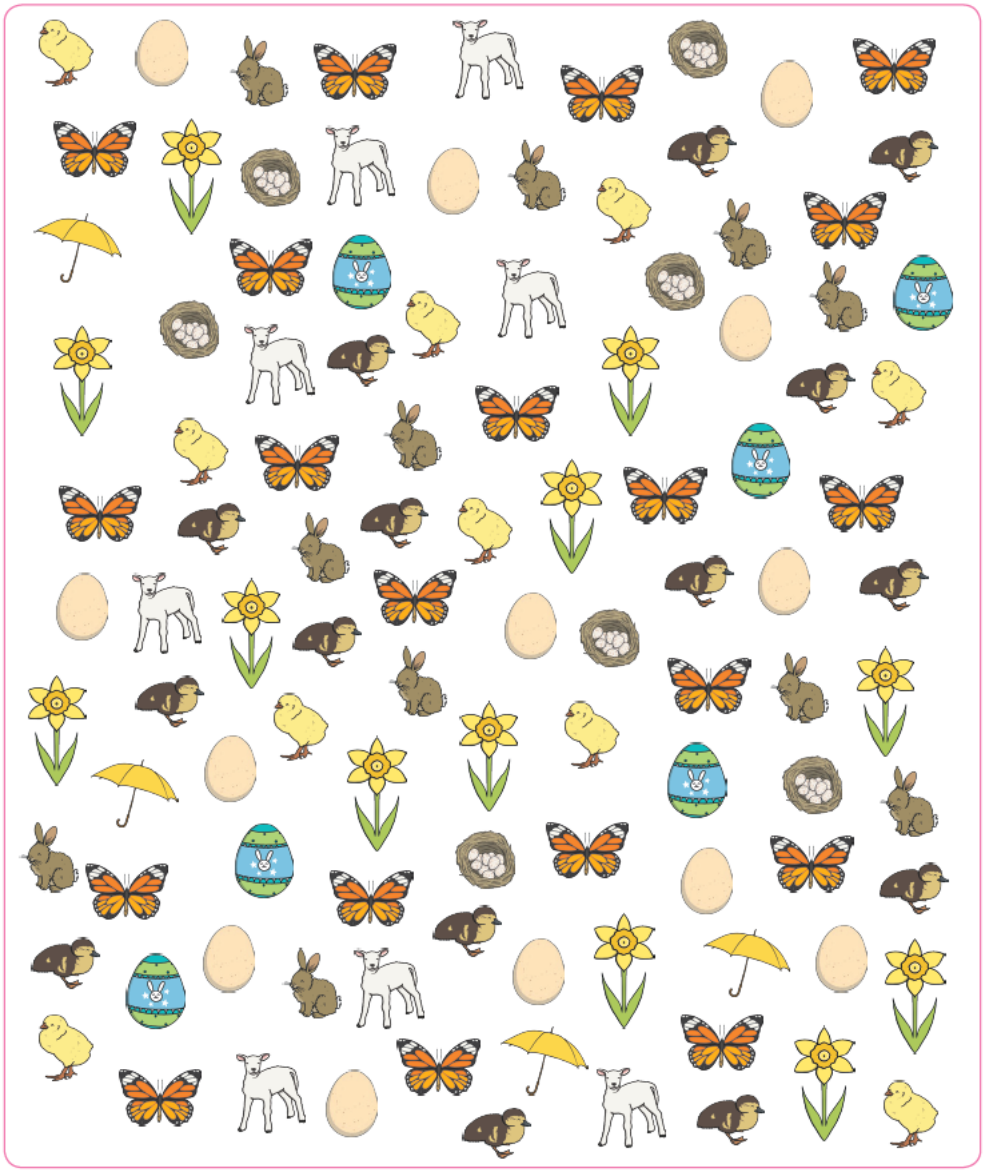

How many of each thing did you find? Draw the object and write the number in the box next to it.	

Counting in 5s Mazes

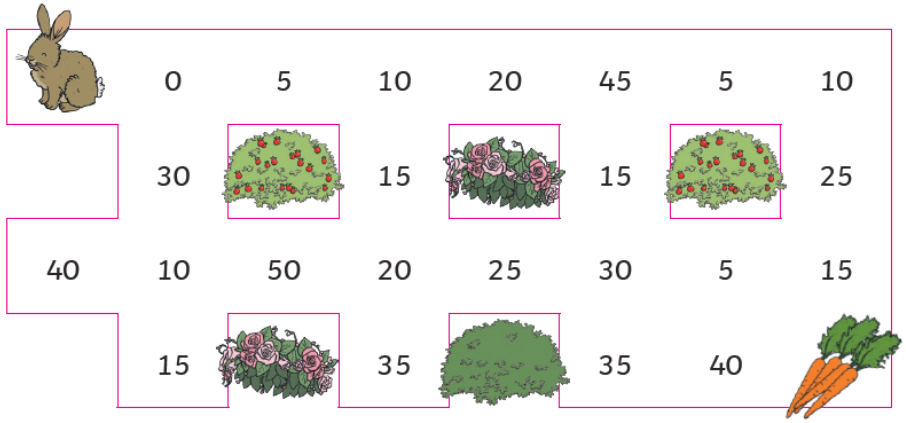

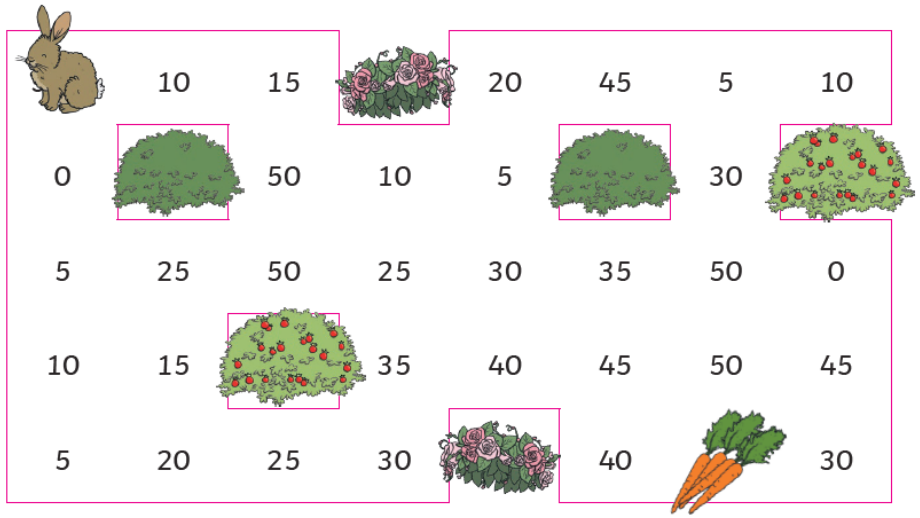

Help the rabbit find the path through the mazes to the carrots by counting on in fives from zero.

Challenge

Complete this sequence.

0 5 ☐ 15 20 ☐ 30 ☐ 40 45 ☐

Measuring Length and Height

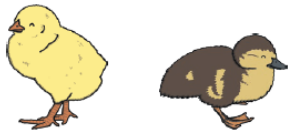

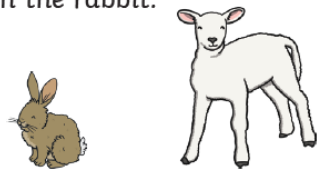

Use the words 'shorter' and 'taller' to make these sentences correct.

The chick is ☐ than the duckling.

The duckling is ☐ than the chick.

The rabbit is ☐ than the lamb.

The lamb is ☐ than the rabbit.

Are the sentences true or false? Ring the correct answer.

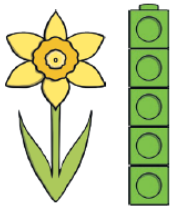

The daffodil is 5 cubes tall.

true false

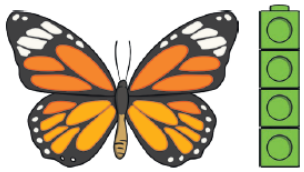

The butterfly is 10 cubes tall.

true false

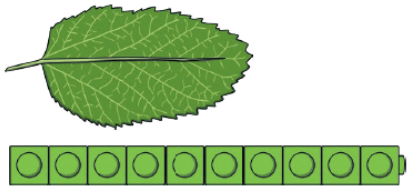

The leaf is 10 cubes long.

true false

2D Shape Hunt

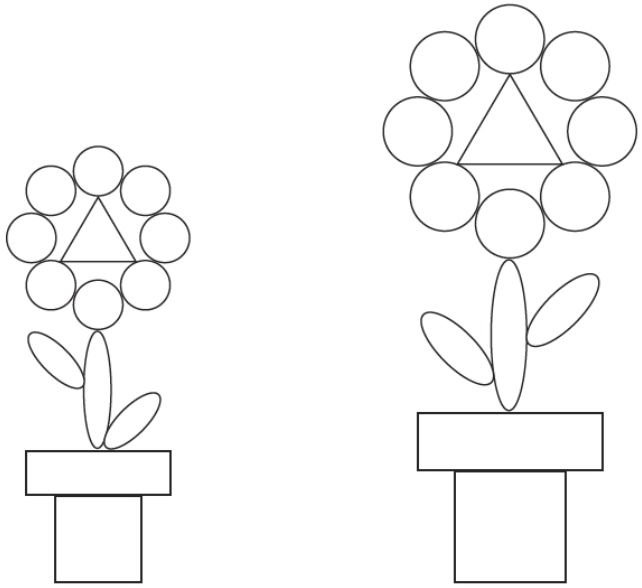

Count and colour the 2D shapes hidden in these spring flowers.

Shape	Colour	How many?
circle	pink	
triangle	yellow	
rectangle	brown	
oval	green	

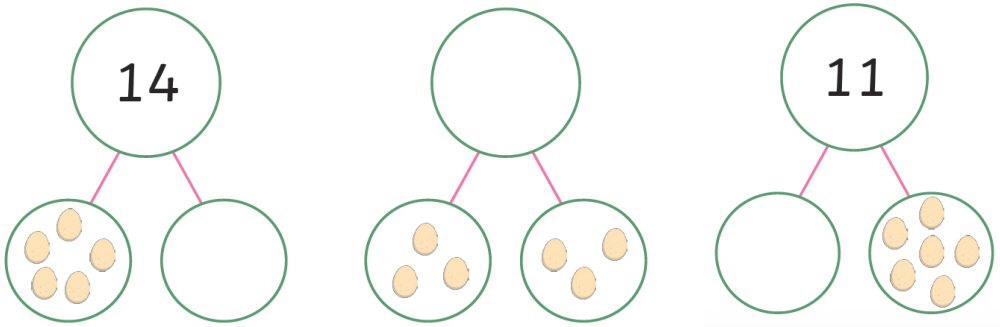

Complete the part-part-whole pictures by writing numbers or drawing the eggs in the empty circles.

Spring Number Bonds

Can you think of some pairs to 10 and 20?

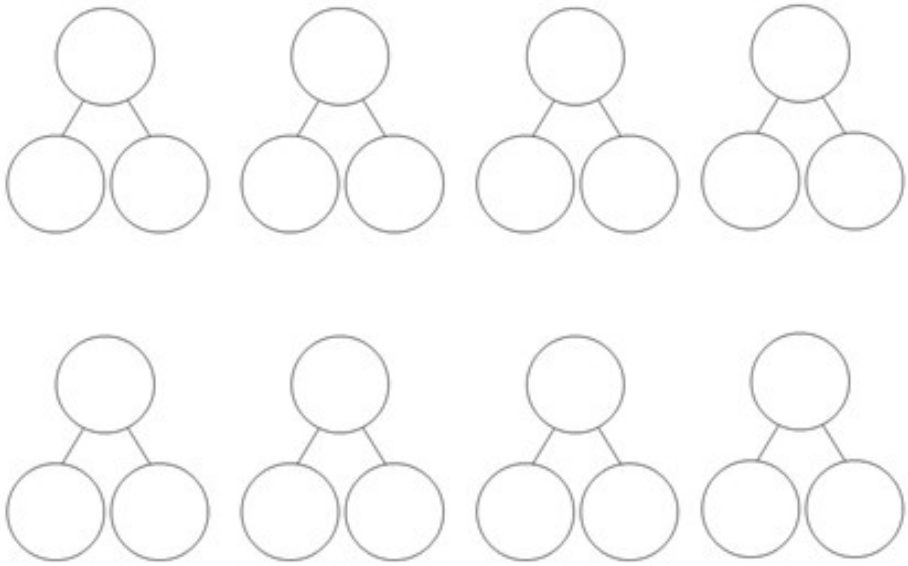

Fill in the part whole models: