Year 3

Statistics

Name _____

1 The pictogram shows the number of animals on a farm.

Animal	Number on farm
Sheep	★★★½
Horses	★★
Chickens	★★★½
Cows	★★★★★

★ = 10 animals

How many cows are there on the farm?

50 cows

1 mark

How many more sheep are there than horses?

15

1 mark

How many animals are there altogether?

140 animals

1 mark

2 Class 3 voted for their favourite drink.

The results are shown in the pictogram.

Drink	Number of children
Apple Juice	▽▽▽
Orange Juice	▽▽▽▽▽▽
Milk	▽▽▽▽[
Water	▽▽▽[

▽ = 2 drinks

7 people like water the most.

Complete the pictogram.

1 mark

Complete the sentences.

The most popular drink is orange juice

3 more children like milk than apple juice

Less children like apple juice than water.

3 marks

3

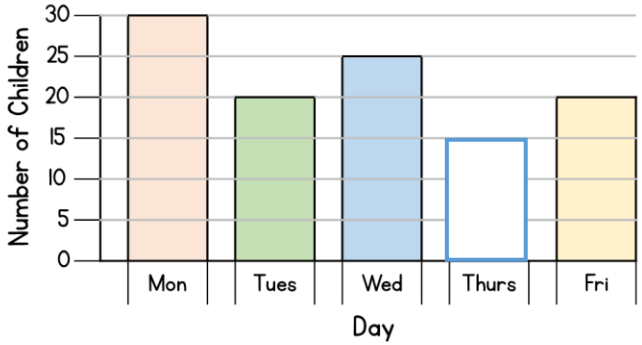

The table and bar chart show how many children attend breakfast club each day.

Day	Number of Children
Monday	30
Tuesday	20
Wednesday	25
Thursday	15
Friday	20

Complete the table and bar chart. (1 mark for each)

3 marks

How many more children attend on Monday than on Friday? 10

1 mark

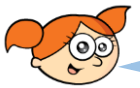

Alex says,

Less than 100 people go to breakfast club each week.

Do you agree? Explain your answer.

No because the total number of children is 110

1 mark

4

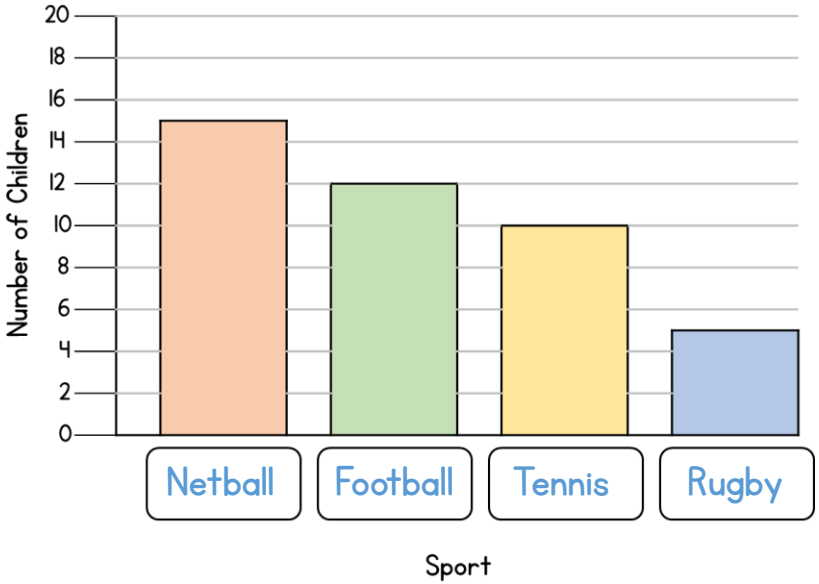

Use the information to complete the missing labels on the bar chart.

Netball is the most popular sport.

Three times as many people like netball as like rugby.

Twice as many people like tennis as like rugby.

The number of people who like football is more than 10

3 marks

Circle how confident you feel with statistics.

1	2	3	4	5
Not confident				Very confident