I can make equal groups of 2, 5 and 10.

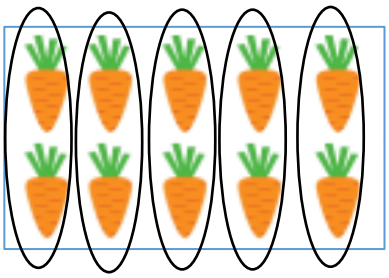

Circle each group and use the sentence to say how many of each group there are. You could challenge yourself to add '_ lots of _ is equal to _' (working this out by counting in steps of 2, 5 or 10)

For example:

There are 5 groups of 2.

5 lots of 2 is equal to 10.

How many equal groups of 2 can you make?

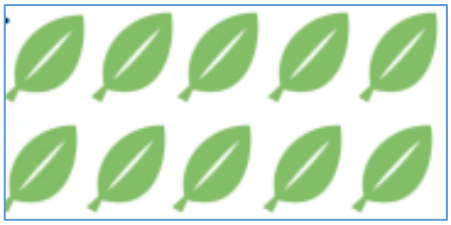

There are .....groups of 2.

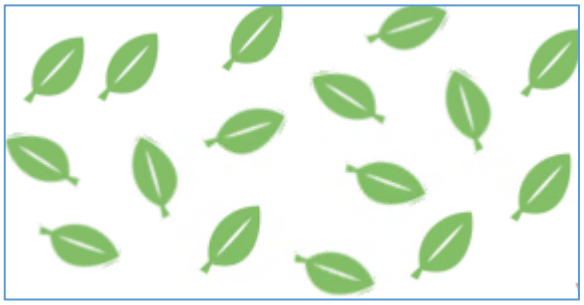

There are .....groups of 2.

How many equal groups of 5 can you make?

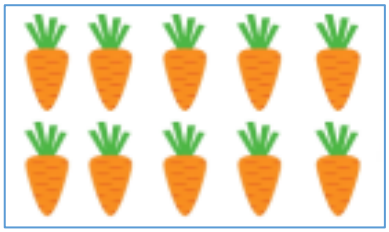

There are .....groups of 5.

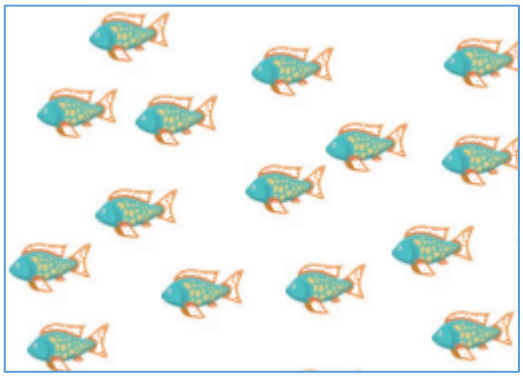

There are .....groups of 5.

How many equal groups of 10 can you make?

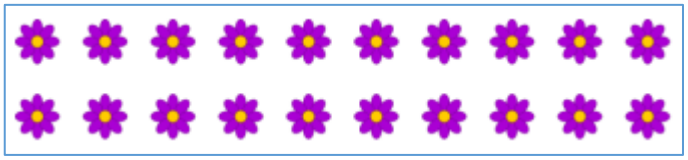

There are .....groups of 10.

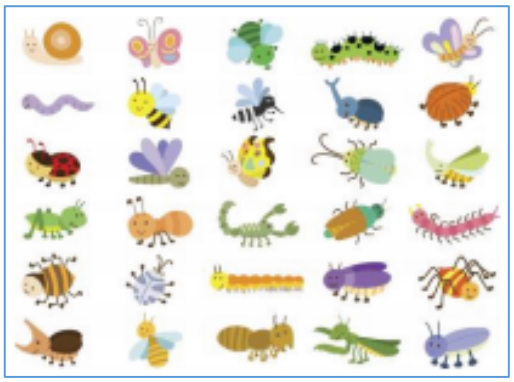

There are .....groups of 10.

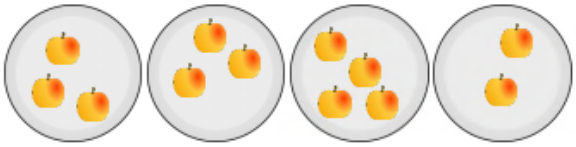

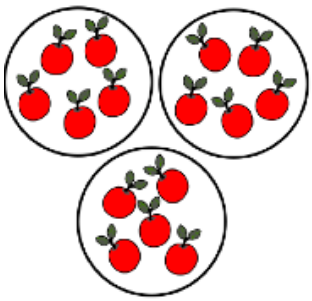

Bob is sharing his fruit.

Has he made equal groups?

Explain your answer.

Tom says there are 5 groups of 3 tomatoes.

Is he right?

Explain your answer.

3a.

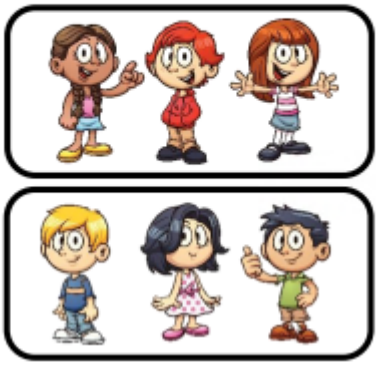

Mary has grouped 6 children into equal groups of 2. What mistake has she made?